1 5 7

Number Formation Workbook

6 2 3

9 4 8

My name is: _____

Number Zero Formation

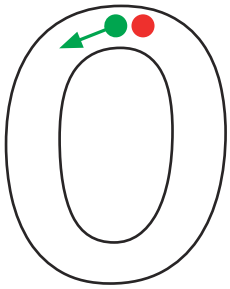

Trace over these numbers and then try writing your own.

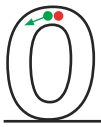

0 0 0 0 0 0 0 0 0 0

Write the answers in the circles.

What is one less than 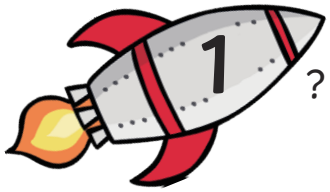

?

What is two less than 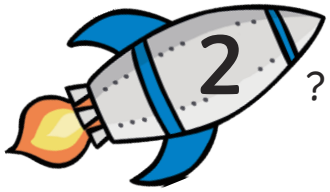

?

What is three less than 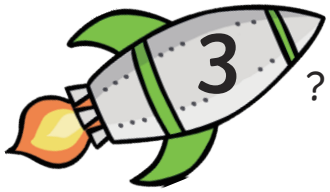

?

Number One Formation

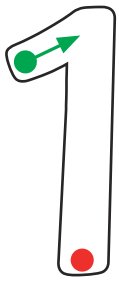

Trace over these numbers and then try writing your own.

1 1 1 1 1 1 1 1 1 1 1 1 1

Write the answers in the circles.

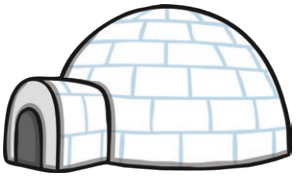

How many igloos?

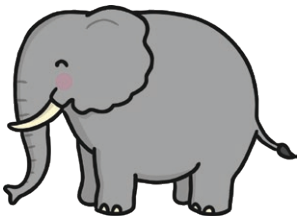

How many elephants?

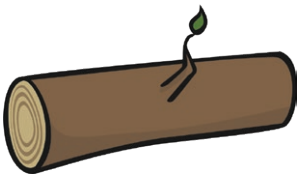

How many logs?

Number Two Formation

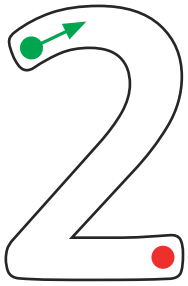

Trace over these numbers and then try writing your own.

2 2 2 2 2 2 2 2 2 2 2 2

Write the answers in the circles.

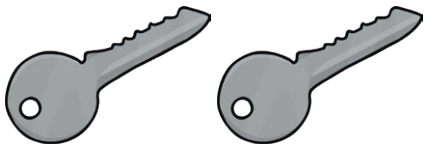

How many keys?

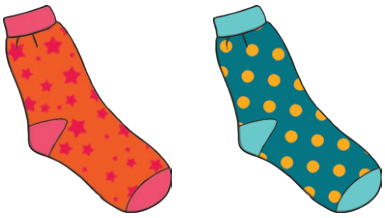

How many socks?

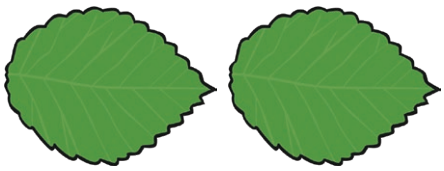

How many leaves?

Number Three Formation

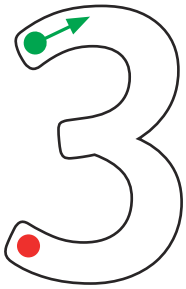

Trace over these numbers and then try writing your own.

3 3 3 3 3 3 3 3 3 3 3

Write the answers in the circles.

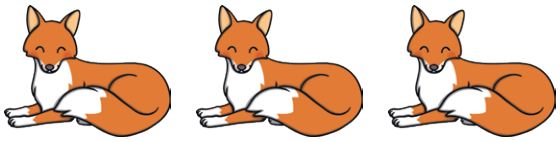

How many foxes?

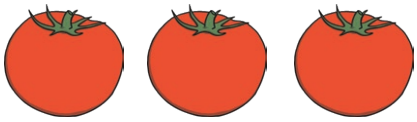

How many tomatoes?

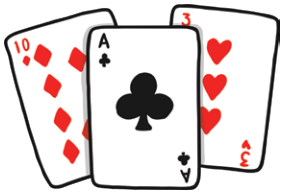

How many cards?

Number Four Formation

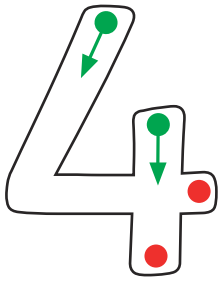

Trace over these numbers and then try writing your own.

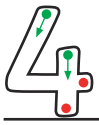

4 4 4 4 4 4 4 4 4

Write the answers in the circles.

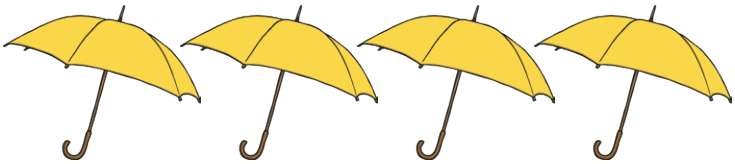

How many umbrellas?

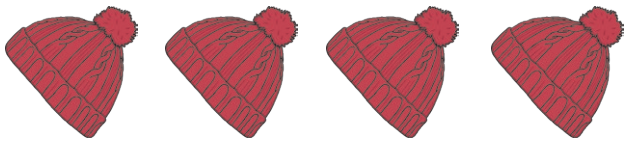

How many hats?

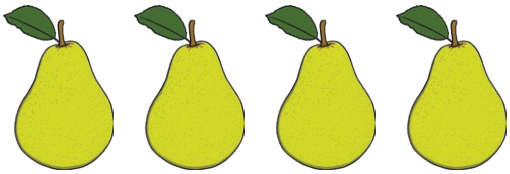

How many pears?

Number Five Formation

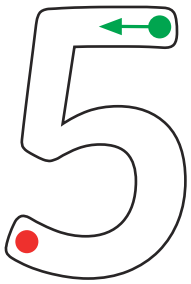

Trace over these numbers and then try writing your own.

5 5 5 5 5 5 5 5 5 5 5

Write the answers in the circles.

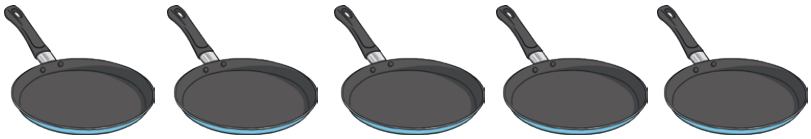

How many pans?

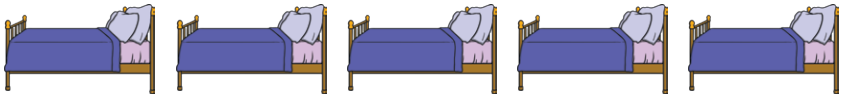

How many beds?

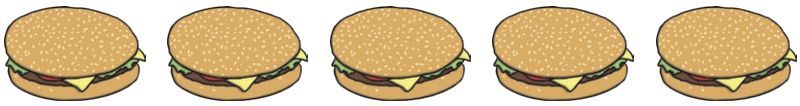

How many burgers?

Number Six Formation

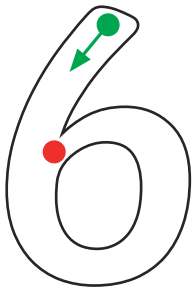

Trace over these numbers and then try writing your own.

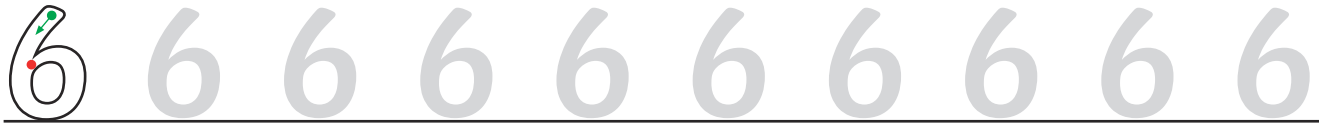

Write the answers in the circles.

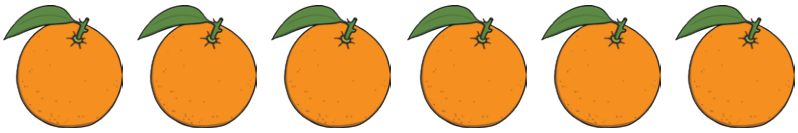

How many oranges?

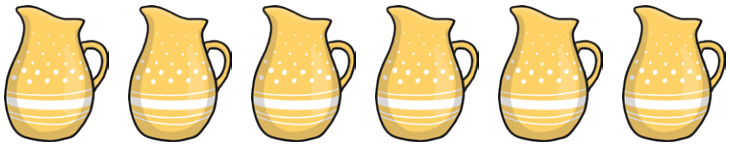

How many jugs?

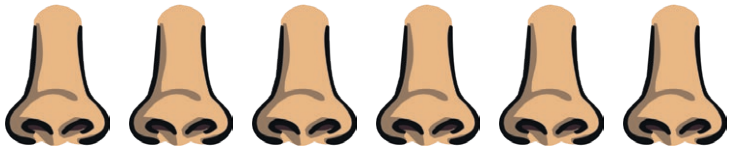

How many noses?

Number Seven Formation

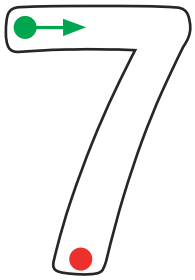

Trace over these numbers and then try writing your own.

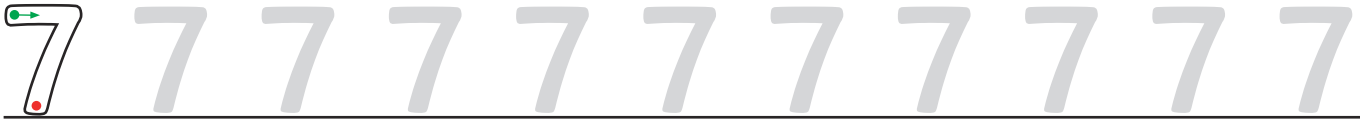

Write the answers in the circles.

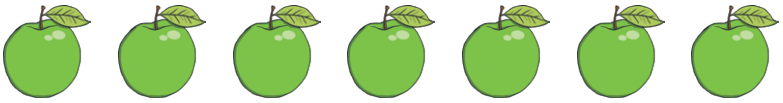

How many apples?

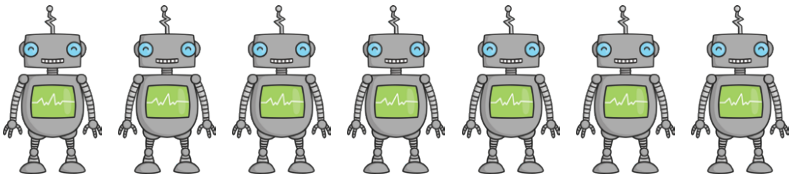

How many robots?

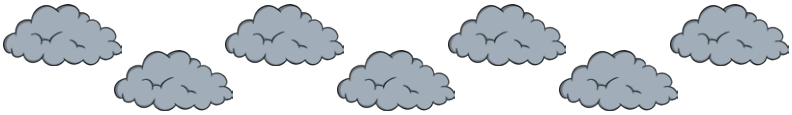

How many clouds?

Number Eight Formation

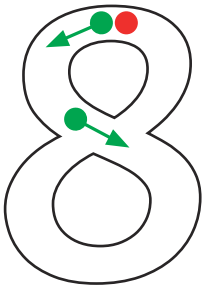

Trace over these numbers and then try writing your own.

8 8 8 8 8 8 8 8 8 8

Write the answers in the circles.

How many muffins?

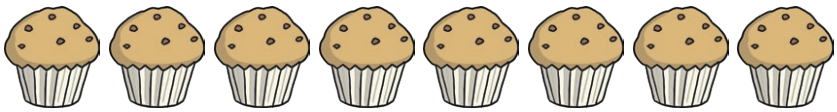

How many beetles?

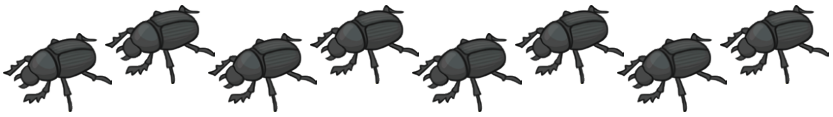

How many lemons?

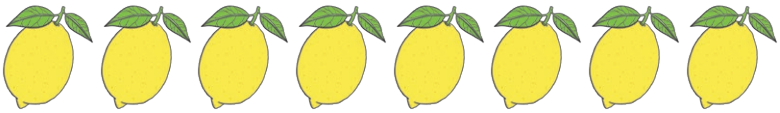

Number Nine Formation

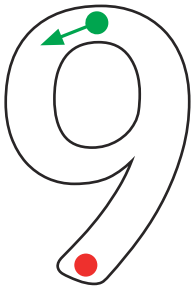

Trace over these numbers and then try writing your own.

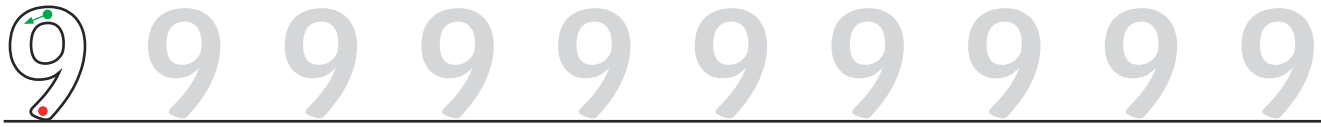

Write the answers in the circles.

How many carrots?

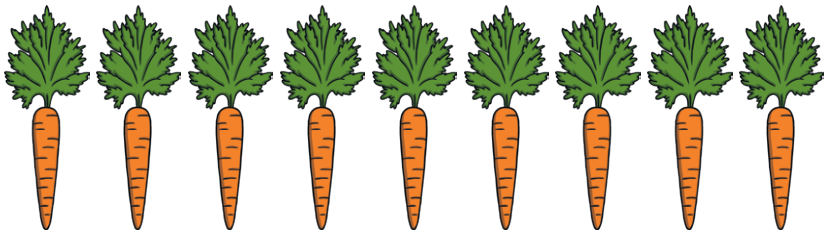

How many flowers?

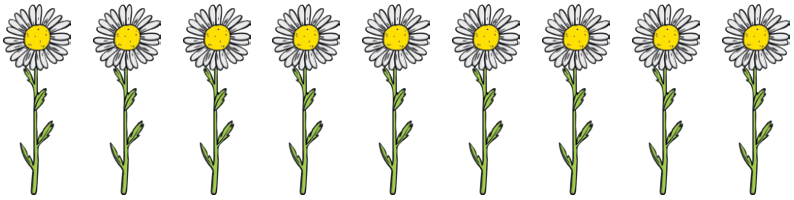

How many frogs?

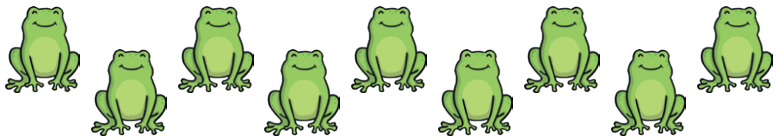