One More and One Less Spotty Animals

Work out what is one more and one less than the number shown in the middle box, using a number line to help you. Draw the correct number of spots on to the animals.

One Less	Given Number	One More
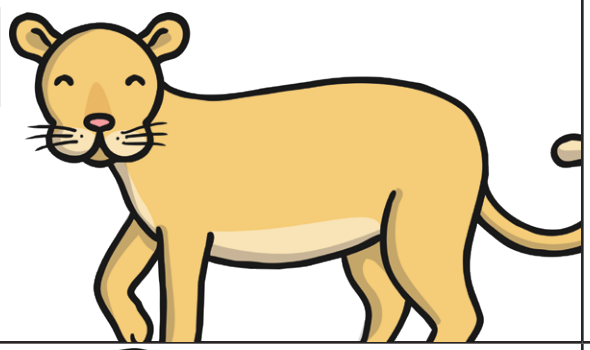	14 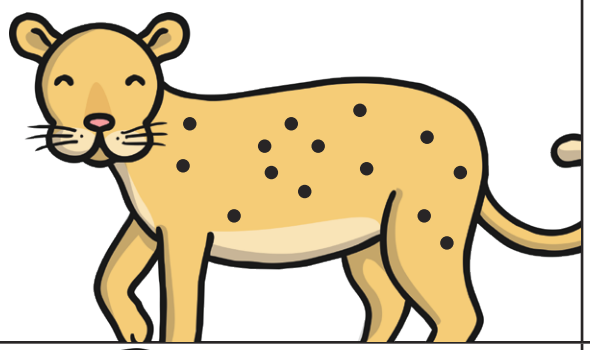	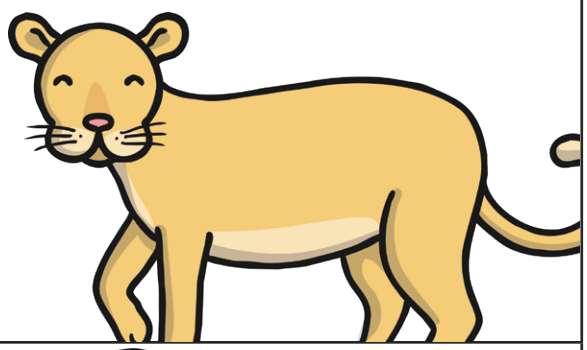
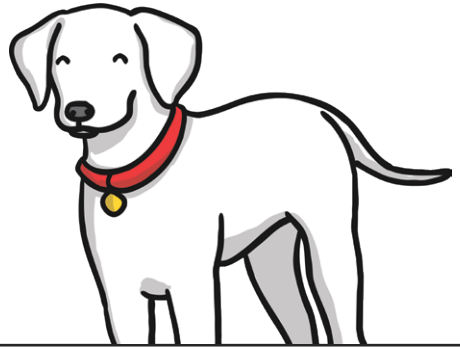	12 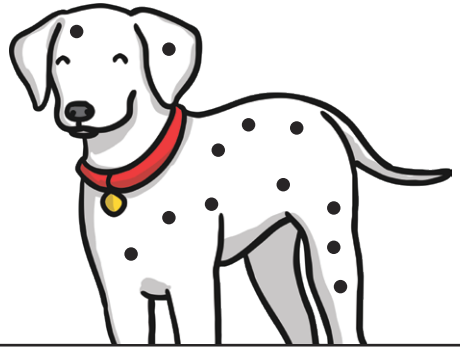	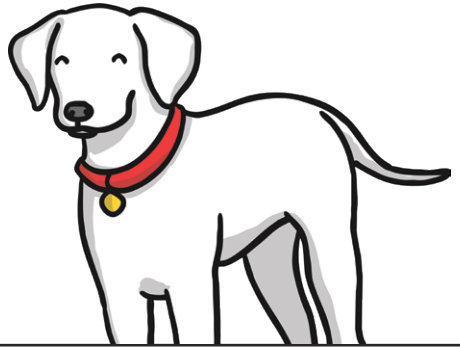
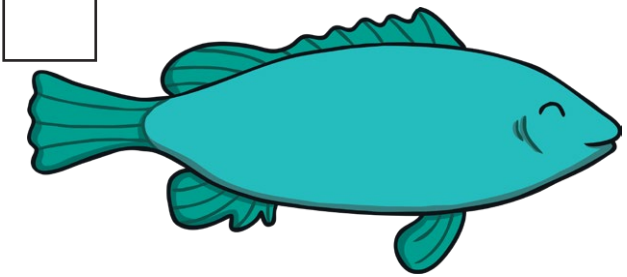	18 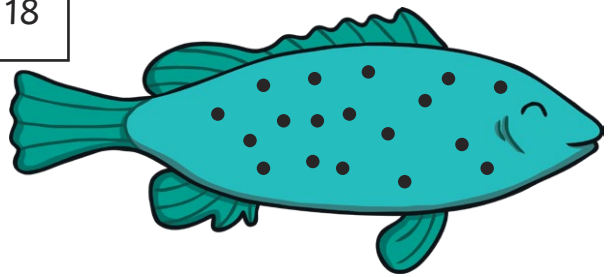	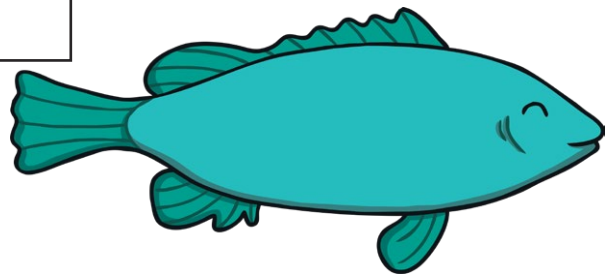